Colégio Miguel de Cervantes

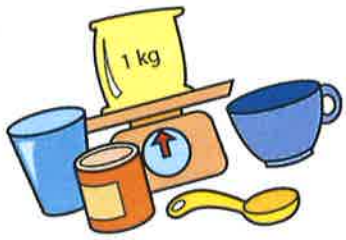


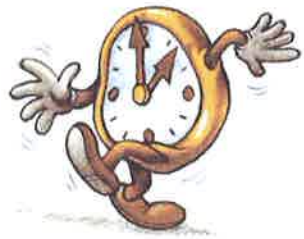

# ÁLBUM DO 5ºB

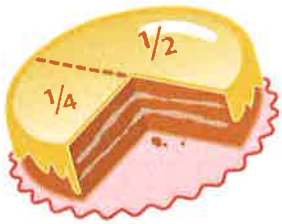


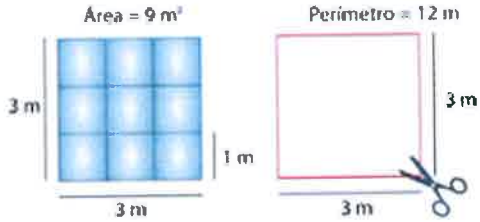


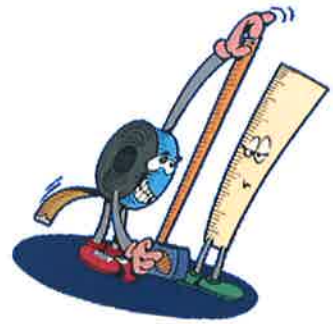

## MATEMÁTICA

2018

# Fração

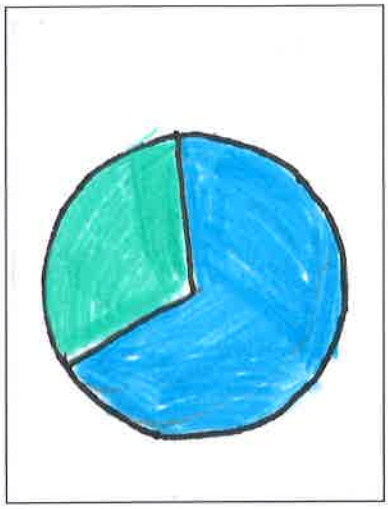

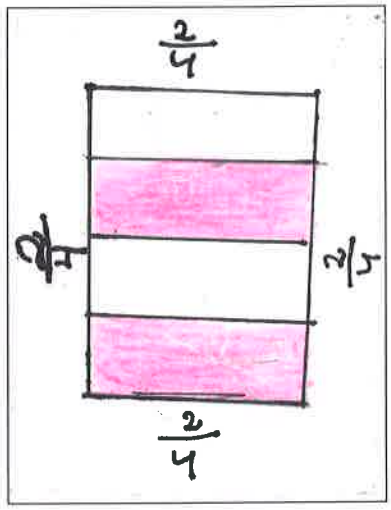


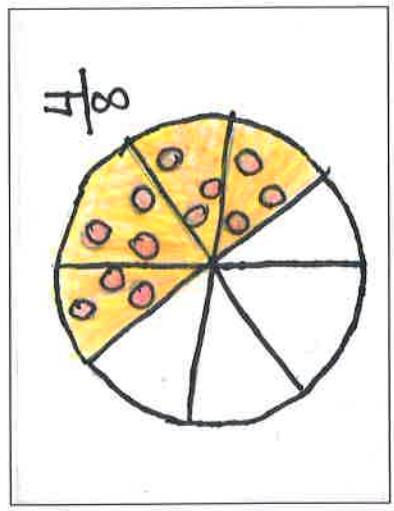


$$\frac{5}{10} = \frac{1}{2}$$

$$\frac{4}{8} = \frac{8}{16}$$

$$\frac{10}{20} = \frac{20}{40}$$

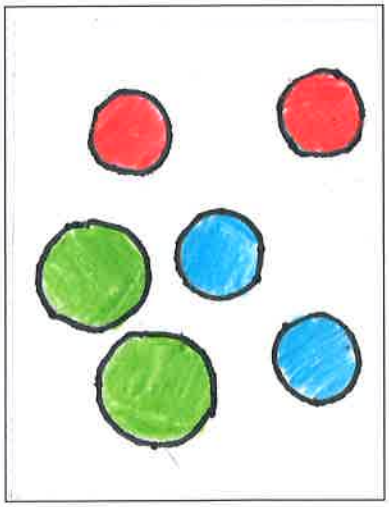

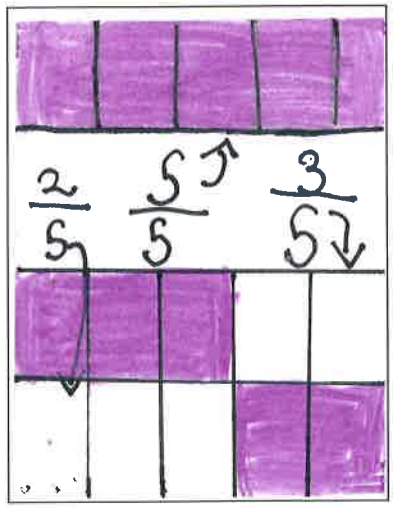


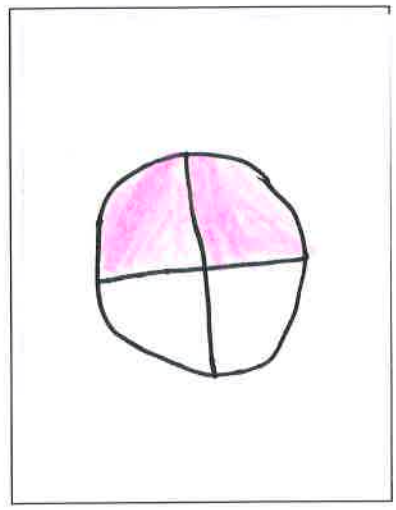

# Medidas de tempo

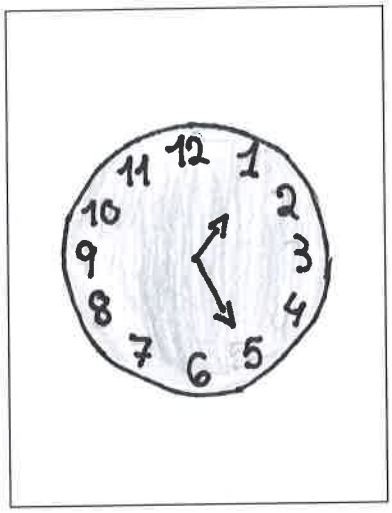

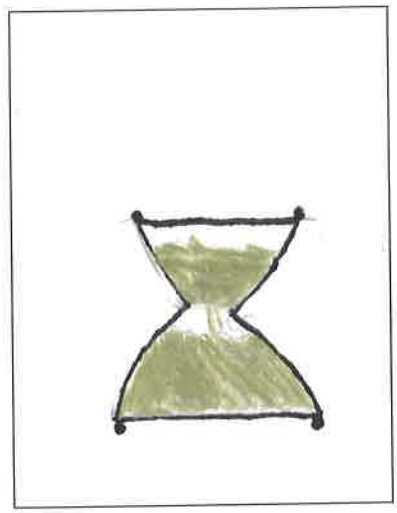

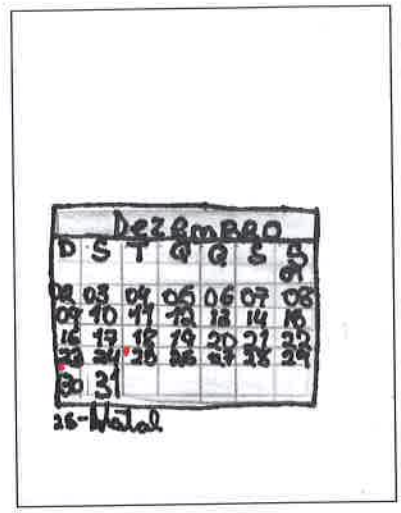


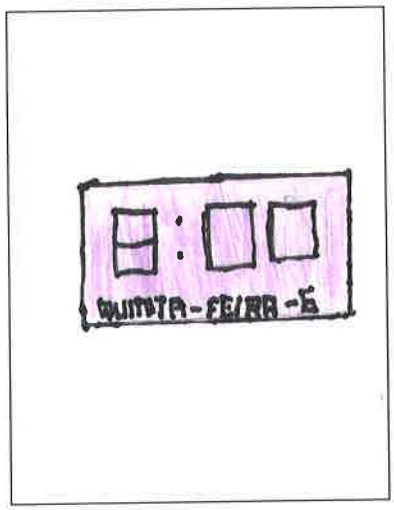


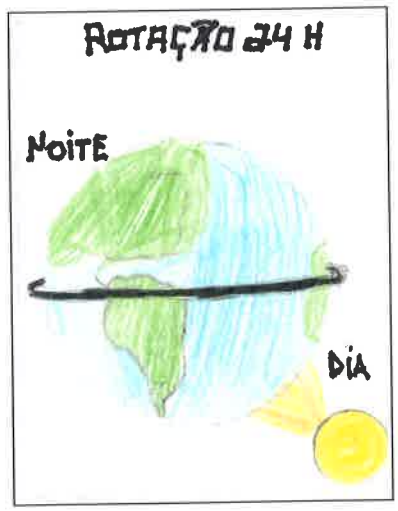


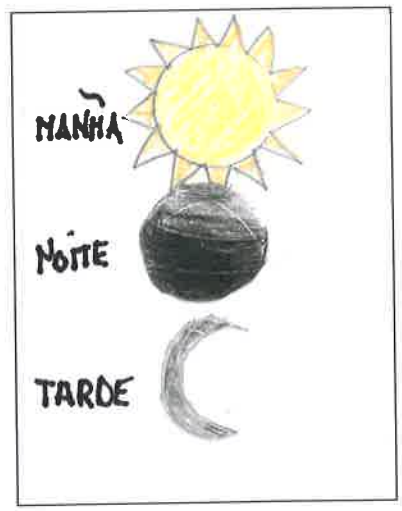


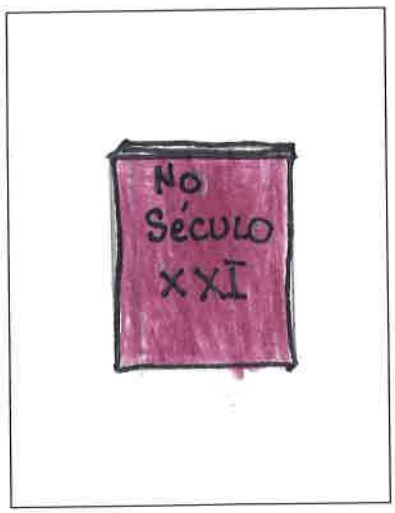


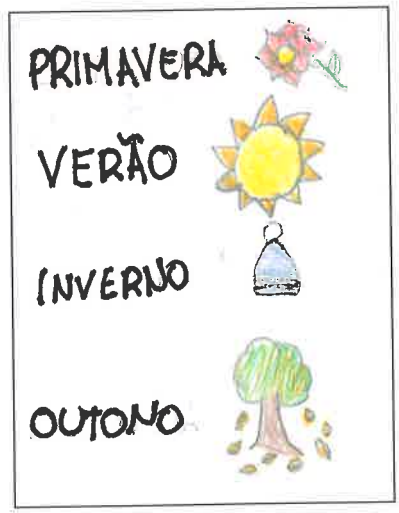


60 SEGUNDOS = 1 min
60 min = 1 hora
24 h = 1 dia
7 dias = 1 semana
4 semanas = 1 mês
12 meses = 1 ano
100 anos = 1 século

# Medidas de capacidade

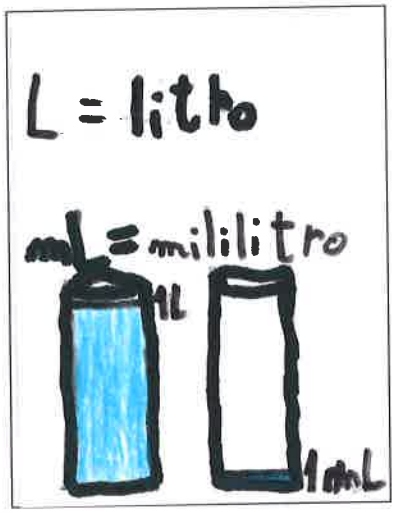


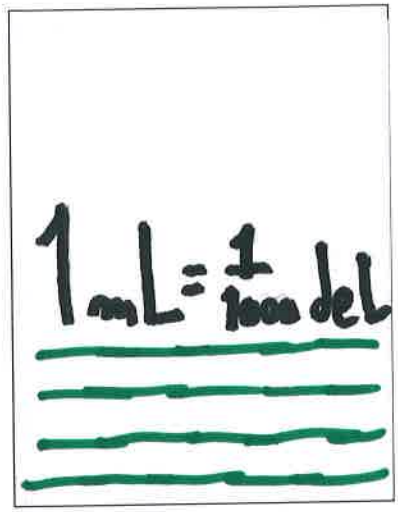


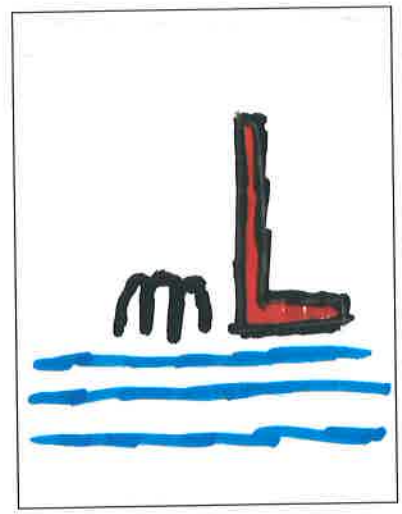


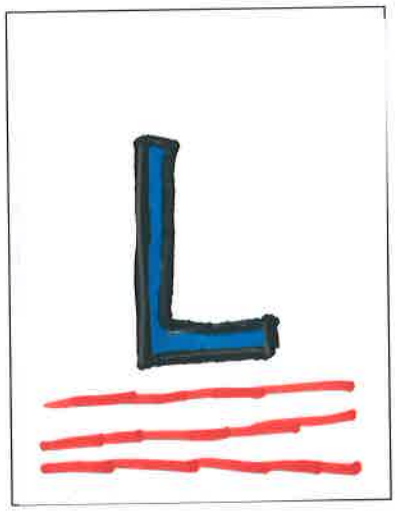


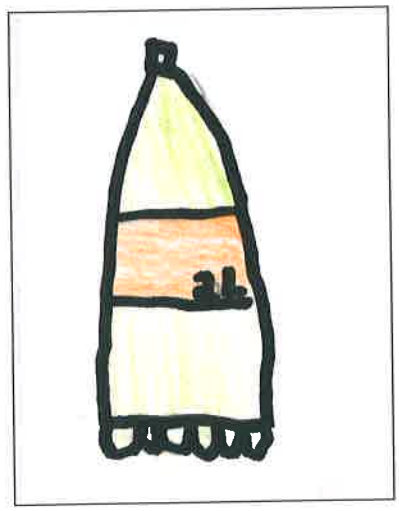


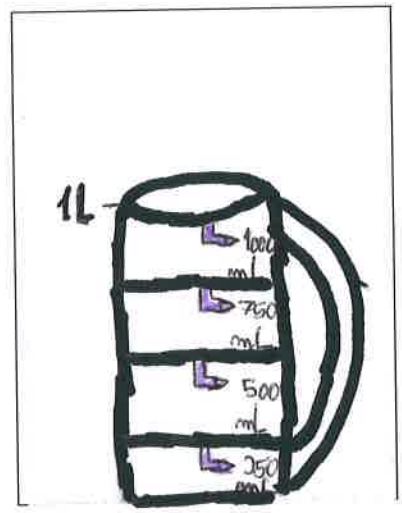


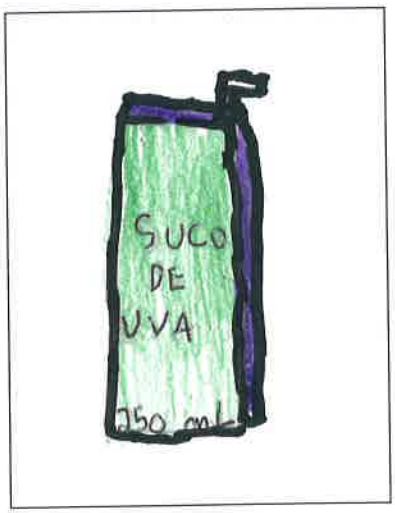


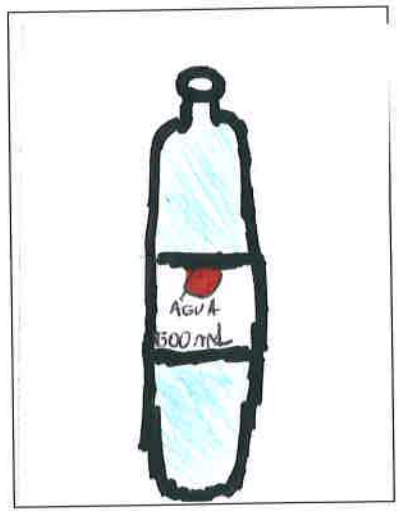


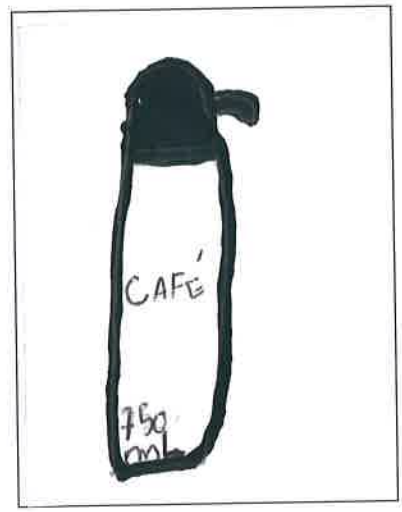

# Medidas de comprimento

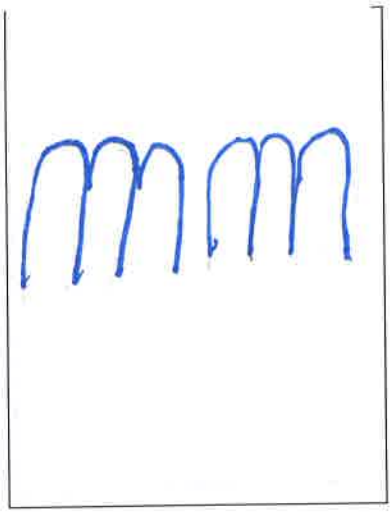


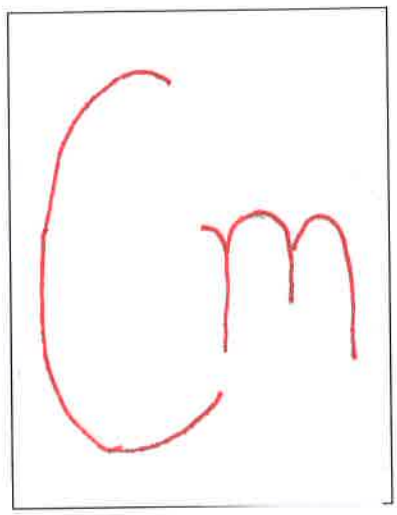


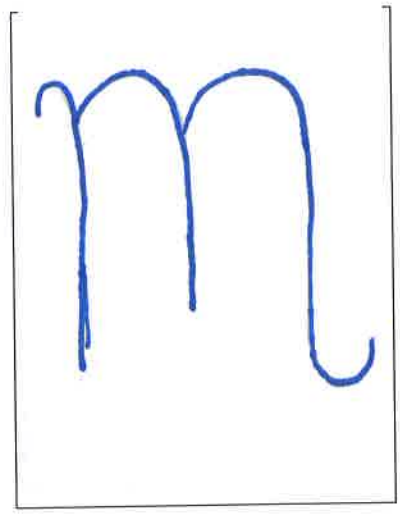


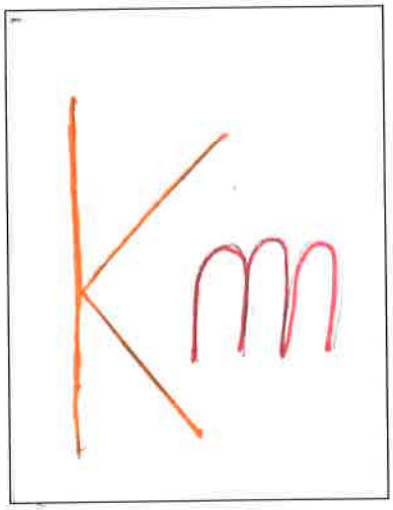


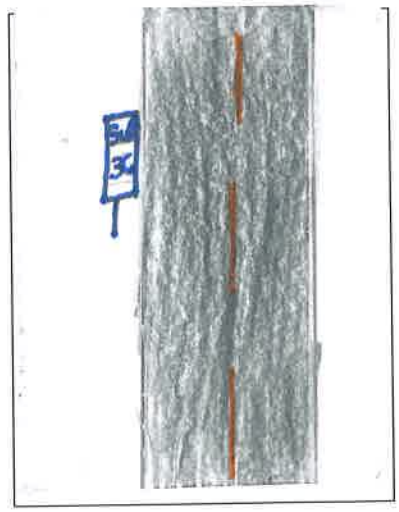

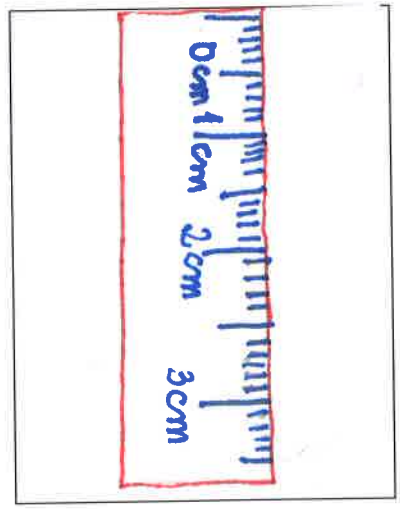


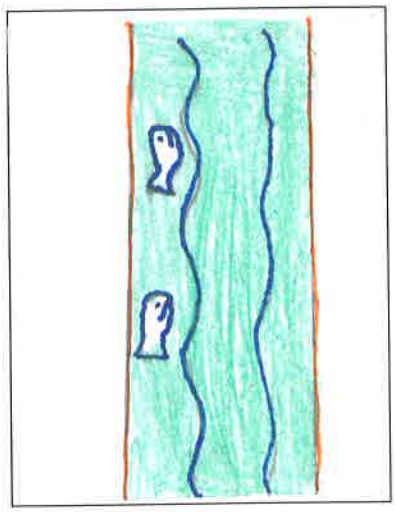

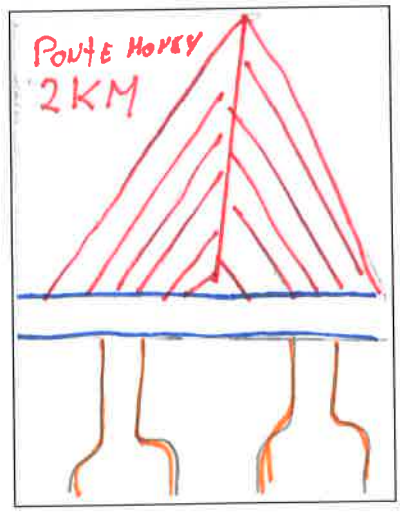


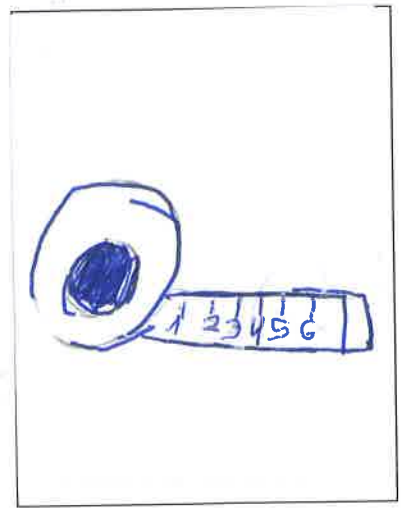

# Medidas de massa

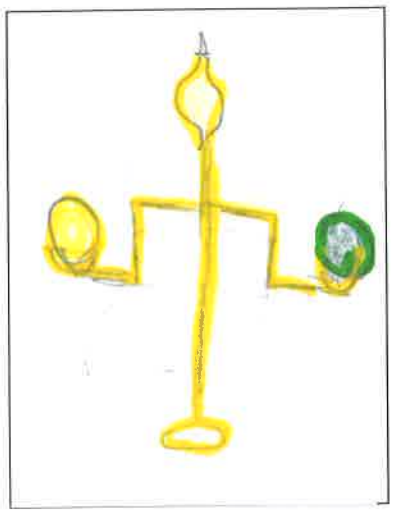

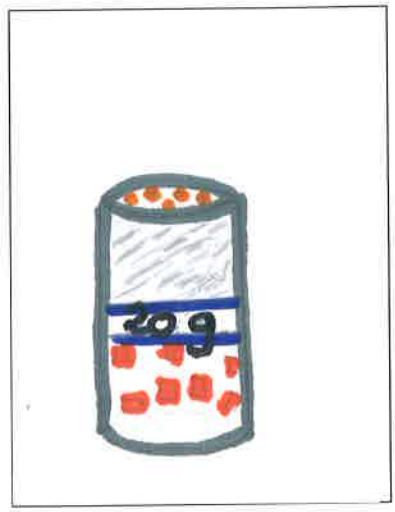


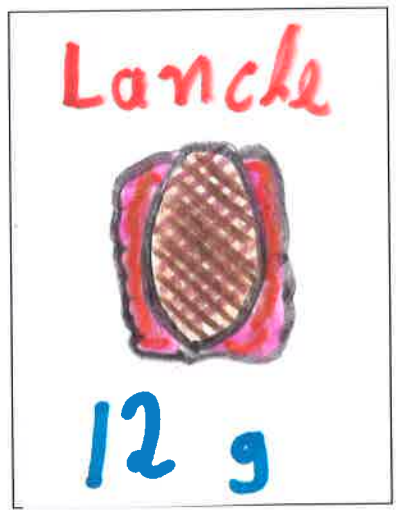


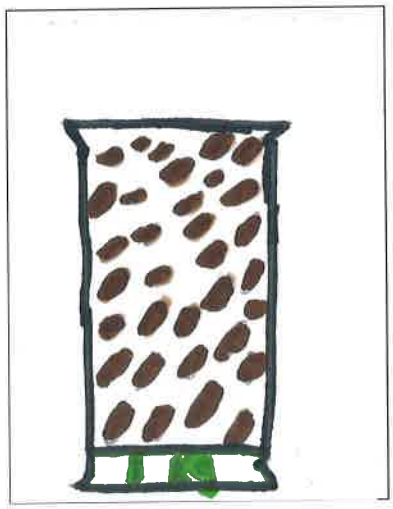


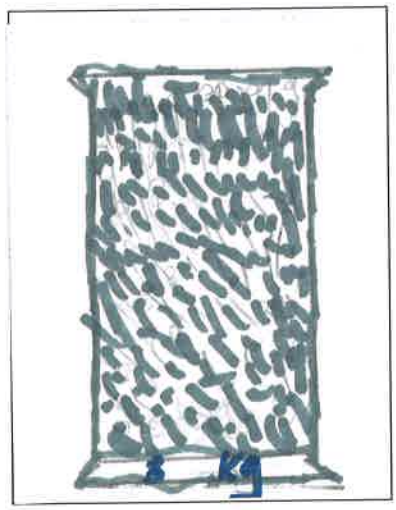


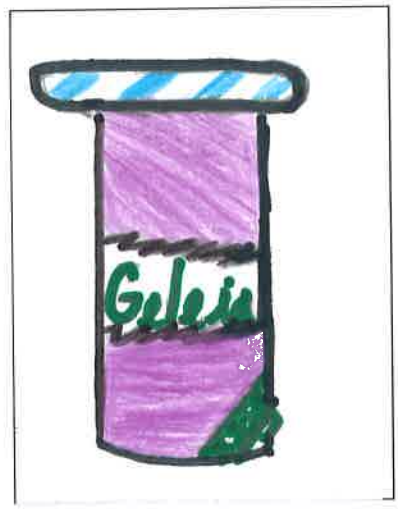


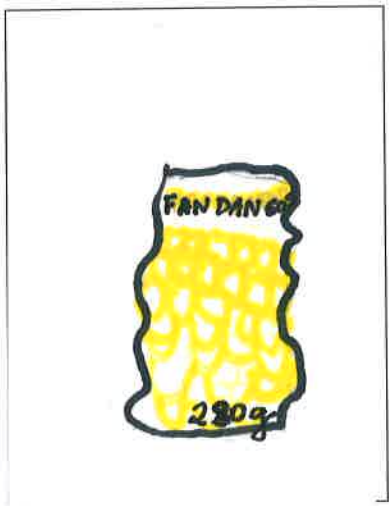


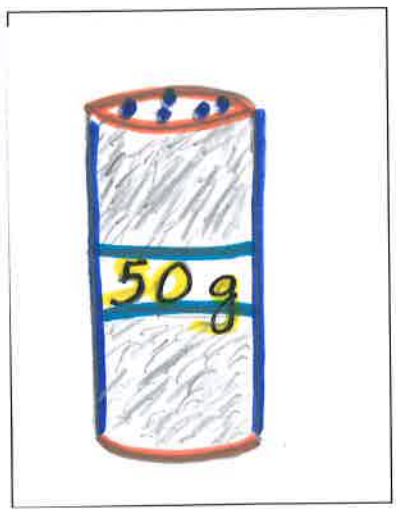


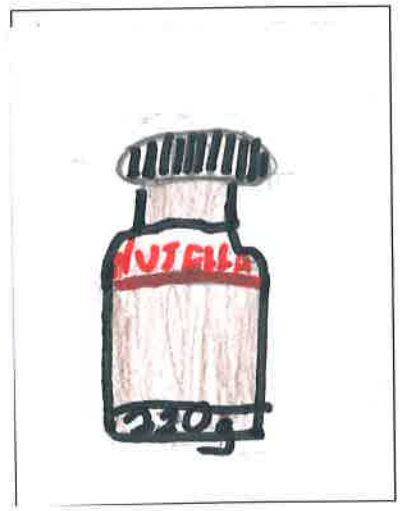

# Perímetro e Área

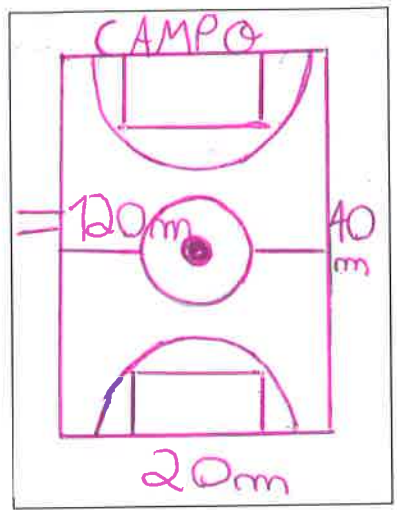

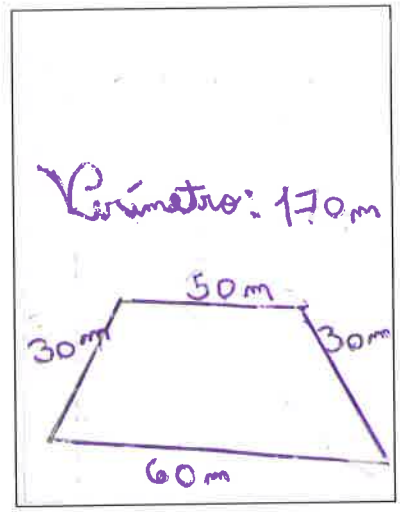

A medida total do contorno de um figura é chamada Perímetro da Figura.

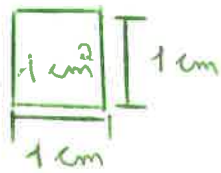

1 centímetro quadrado é o espaço do plano ocupado por um quadrado que tem 1 centímetro de lado.

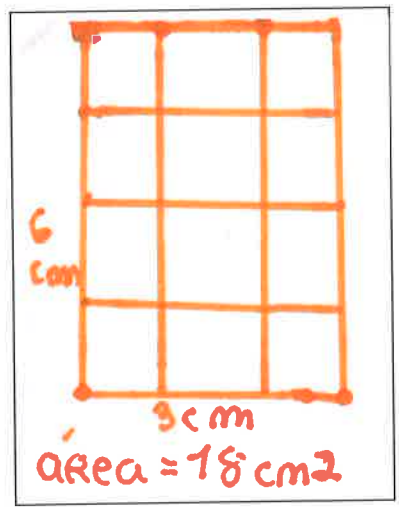

Representamos o centímetro quadrado assim: 1 cm².

# ÁREA

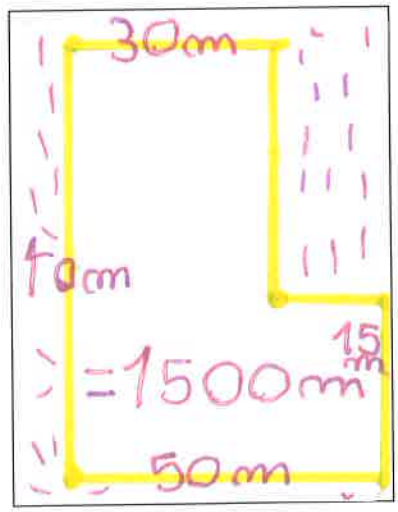


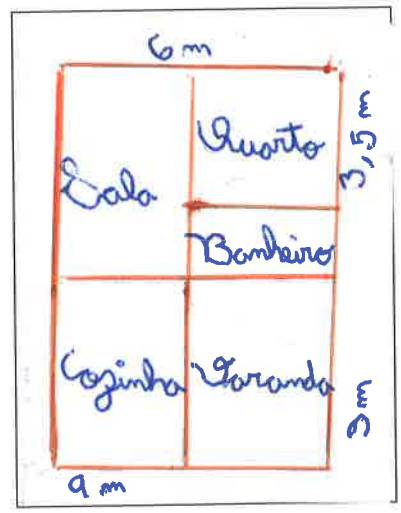

# Operações

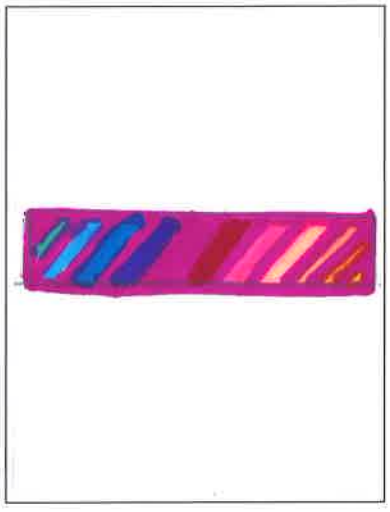

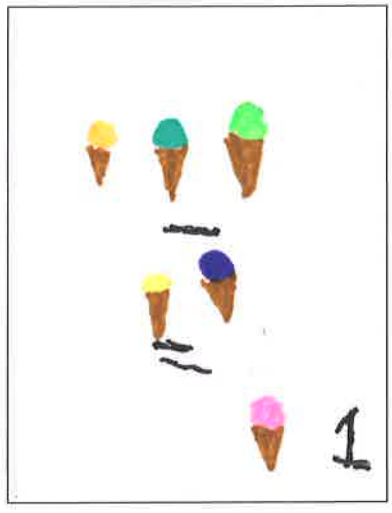


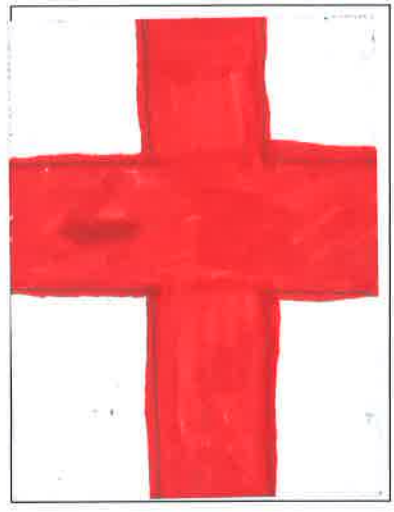

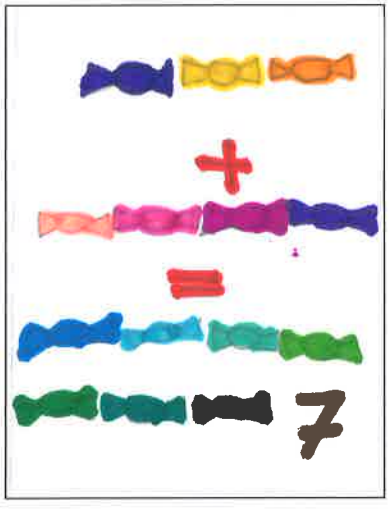


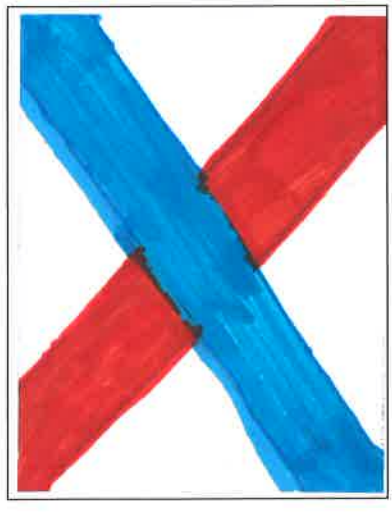

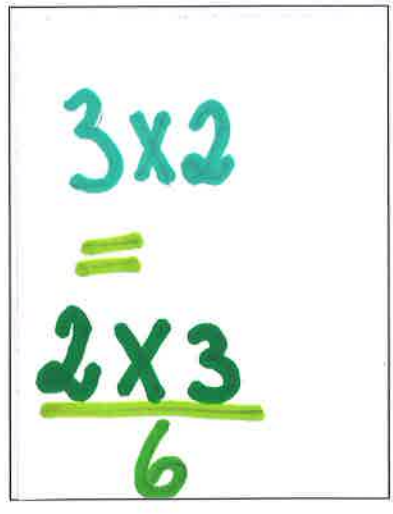


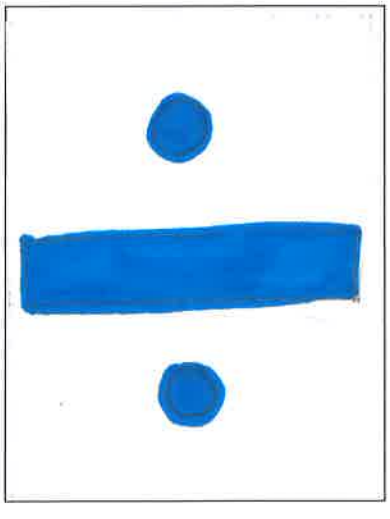

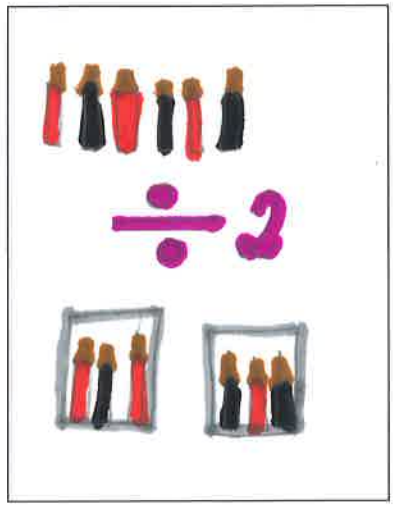


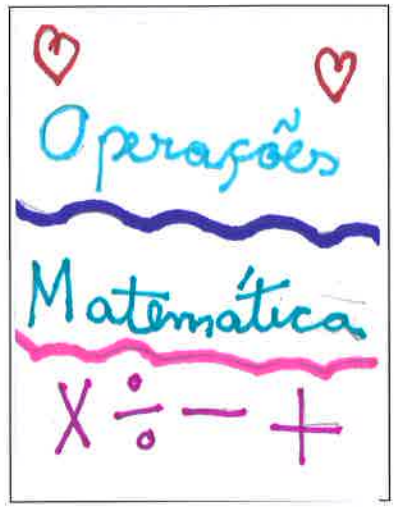

# Gráfico e Tabela

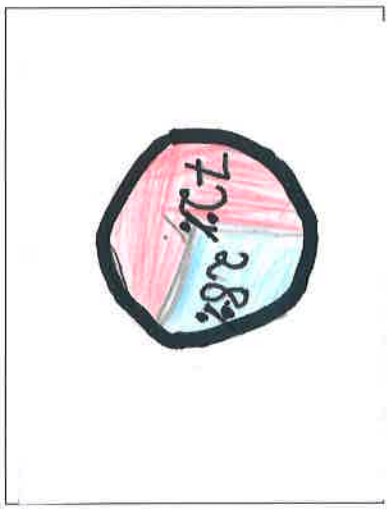


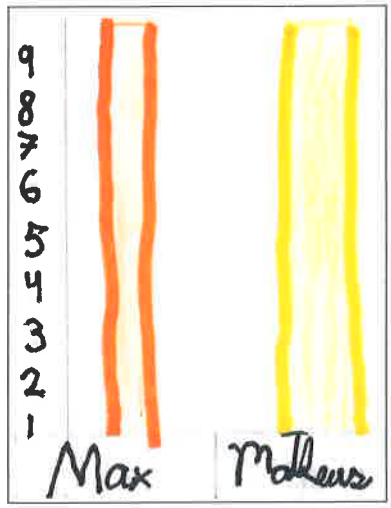


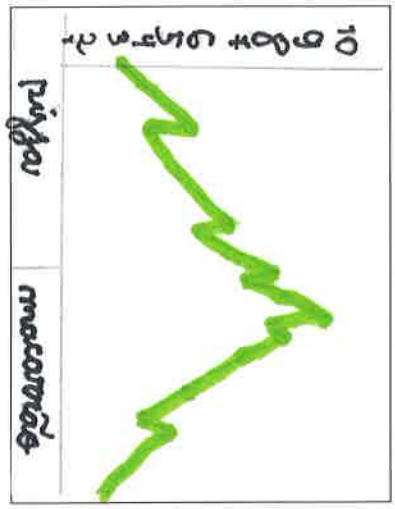


TABELA

| Comida | Votos |
|---|---|
| Pizza | 5 |
| hamburguesa | 49 |
| total | 100 |

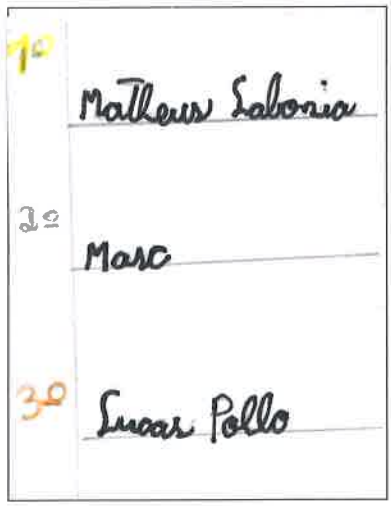


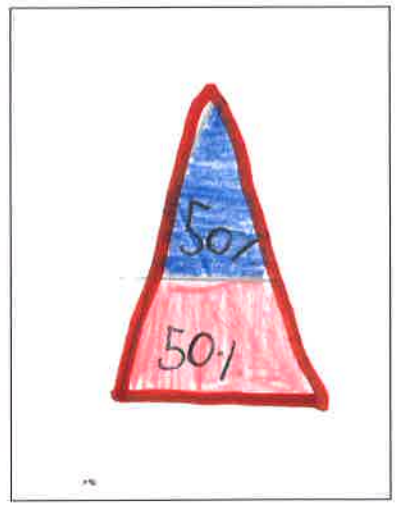


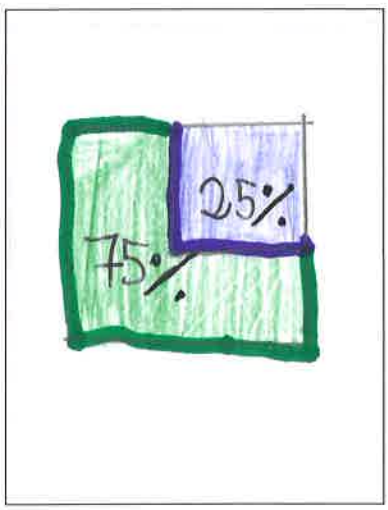


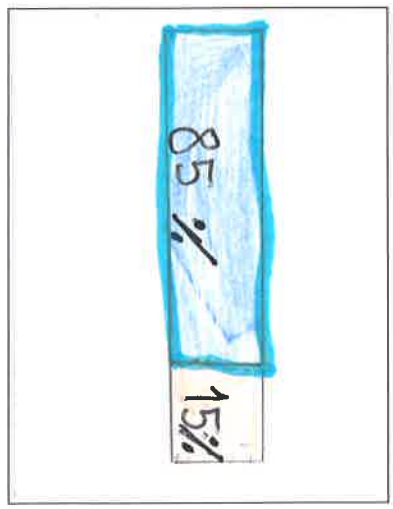


Votos de los personas

| | 2010 | 2012 | 2014 | 2016 | 2018 | 2020 |
|---|---|---|---|---|---|---|
| Luka Modric | 25% | 50% | 50% | 17% | 75% | ? |
| Cristiano Ronaldo | 75% | 50% | 50% | 83% | 25% | ? |

# Sistema monetário

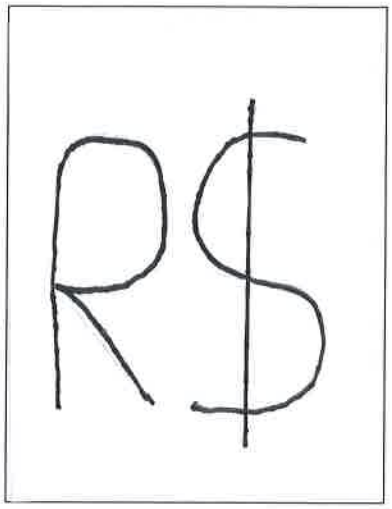


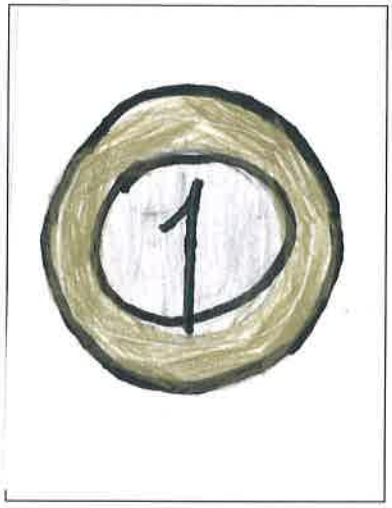


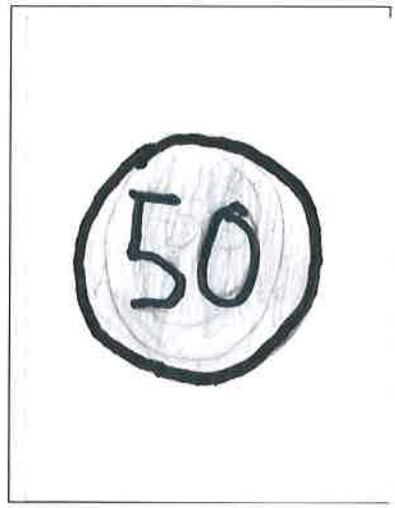


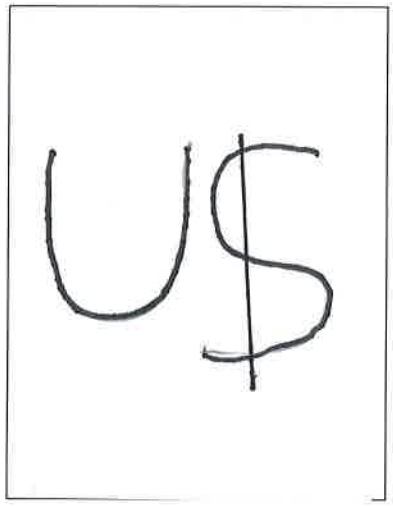


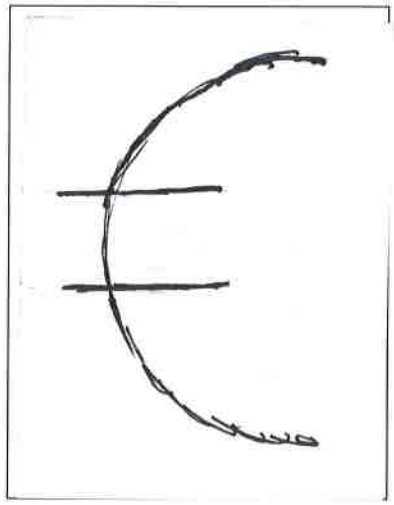

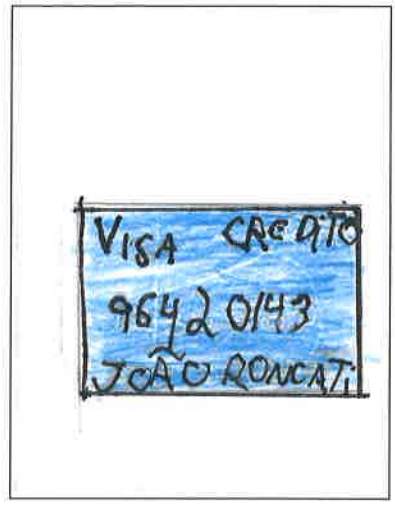


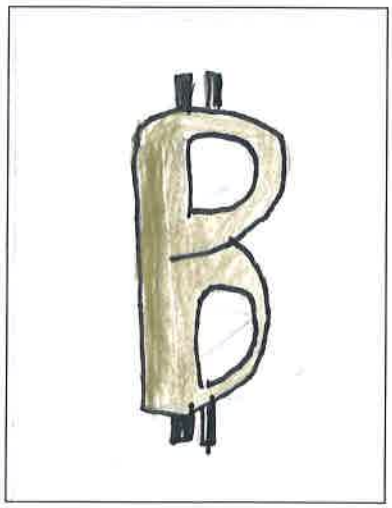

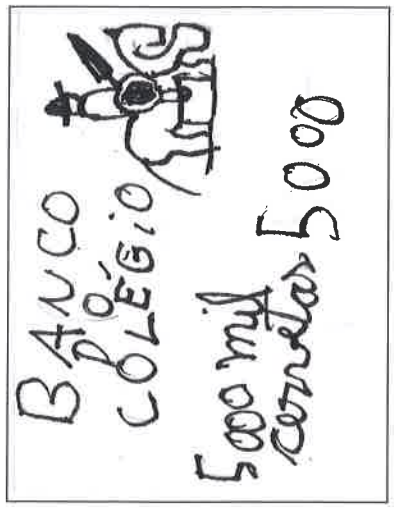


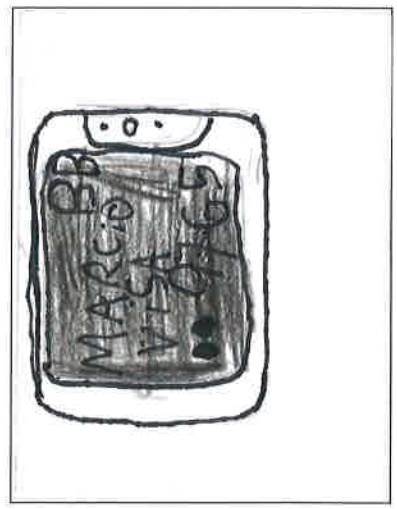

# Algarismos romanos

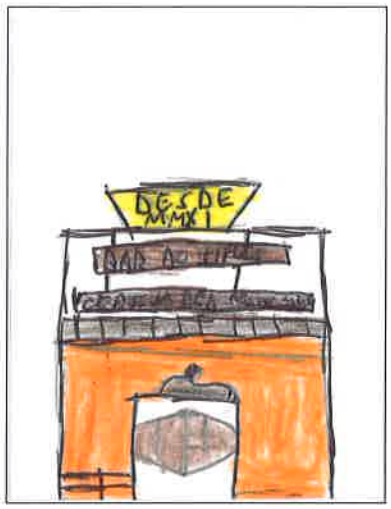


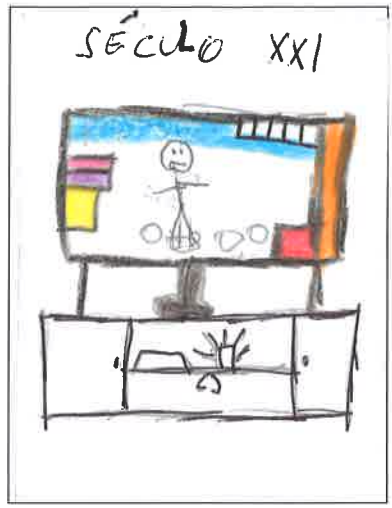


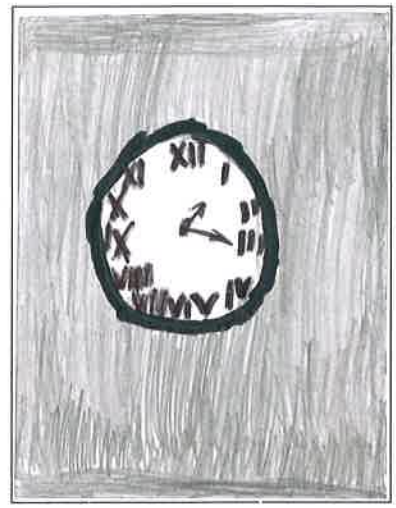

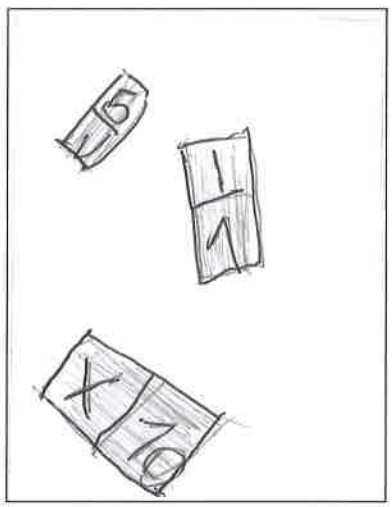


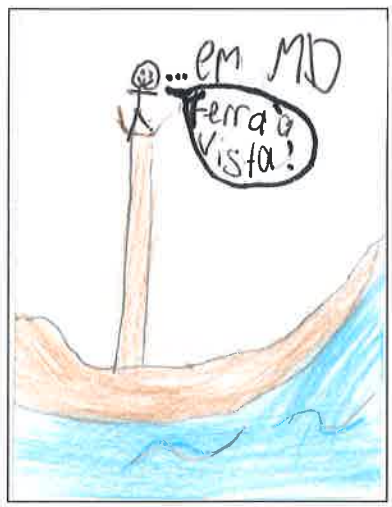


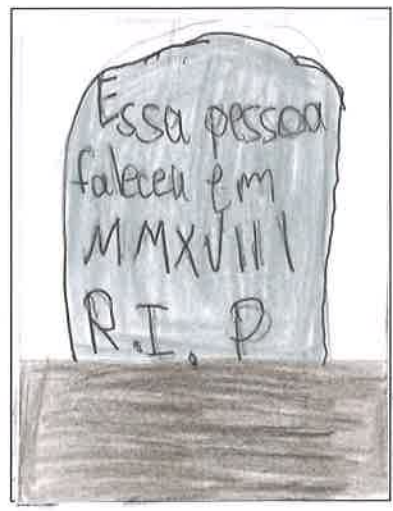


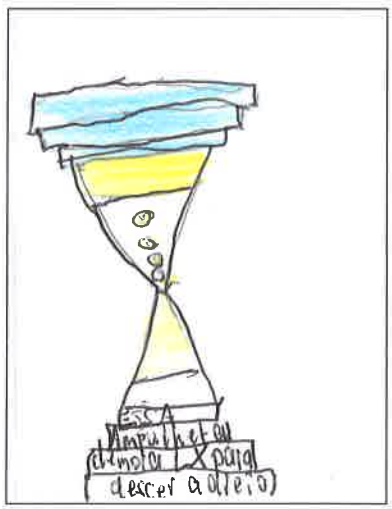


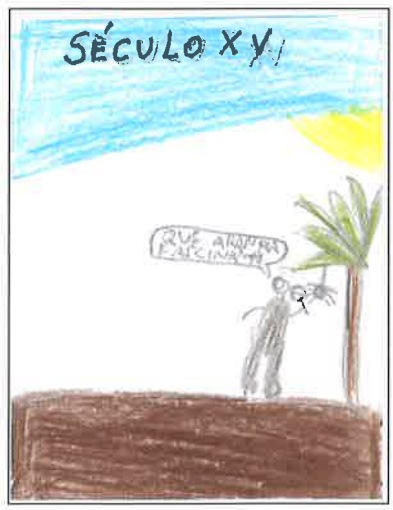


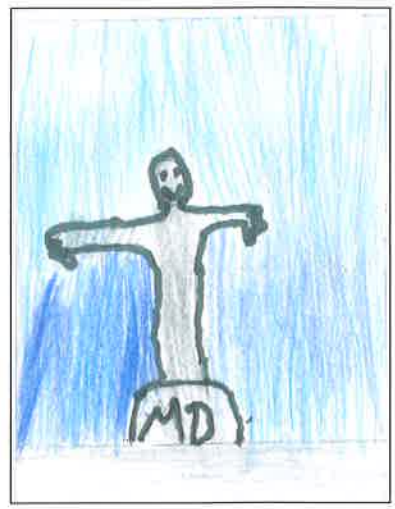